Bronze Topic

Best Buys

Week 3

Lesson Time : 15 - 20 Minutes
Course : Foundation
Grade : 4

Back to Basics | Core | Let's Do It!

GCSE Revision Video 15

- **Prior Checklist:** A pack of A5/A6 revision cards.

  A pen.

- **Our Video Structure:**

  Back to Basics: Quick re-cap.

  Core: *Create* your own revision cards with exam style questions.

  Let's Do It! : *Apply* your revision cards to another set of exam style questions.

Instructions: **Print out** this worksheet and watch the revision video simultaneously.

Pause and Play the video unlimited times to review your work and write the answers in the blank spaces. Once you have written your answers, check these with the tutorial answers, as explained in the video.

Create your OWN revision cards when prompted on the worksheet (Back to Basic and Core sections).

Apply your OWN revision cards when prompted on the worksheet (Let's Do It! sections).

Self Assess yourself (Out of 10) on your revision planner after you have completed the revision video.

WATCH this revision video and MANY others on our FULL courses at ***www.mathsmemory.co.uk***

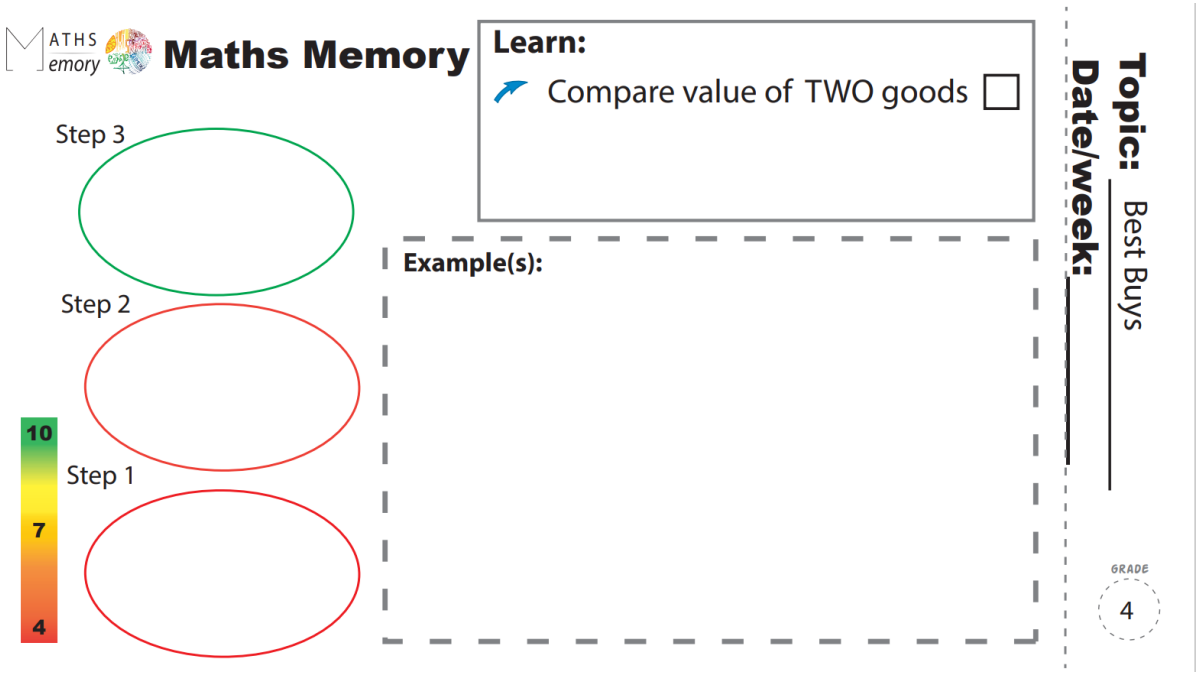

Let's get started and create our Master revision card with this suggested template.

Back to Basics- Starter questions to warm you up

Back to Basics **Topic: Best Buys**

Question 1

Maureen wants to buy a bag of bananas.

Pack A	Pack B
8 bananas £1.10	14 bananas £1.70

Which pack is the best value for money?

Calculator

© 2022 MathsMemory

Core- Create your revision cards with these exam style questions

MATHS memory

Core 1 Topic: Best Buys

Question 1

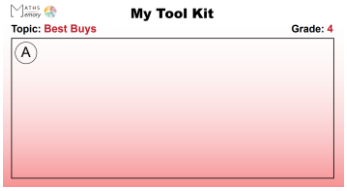

Gemma can enroll on either of these two graphic design courses.

GREAT GRAPHICS	ONLINE GRAPHICS
First lesson Free(+ 2nd lesson 50% off)	Entire online course
All other lessons at standard price	15% discount off standard price

Gemma needs 16 hours of online lessons.
A standard hour is £25.
Which course offers the best value for money for 16 hours of online lessons.

Grade 4 (3 Marks)

Let's get our revision card and create Section A. Look at video for guidance

MATHS memory

© 2022 MathsMemory

Question 3

A shop sells bottled water in 2 different ways

Offer 1	Offer 2
2 litre bottle	5 litre bottle
15 bottles for £6	6 bottles for £10

Which shop offers better value for money? Justify your answer.

Grade 4 (3 Marks)
Calculator

© 2022 MathsMemory

Let's Do It!- Apply your revision cards to another set of exam style questions

MATHS Memory

Let's Do It! Topic: Best Buys

Question 1

Seema needs to fill up petrol in her car.
She needs 30 litres of petrol for her journey.

Petrol Patrol	Petrol Highway
£1.30 per litre	£1.50 per litre
Last 4 litres at 50%	1/10 discount

Which petrol station offers better value for money? Justify your answer.

Grade 4 (3 Marks)
Calculator

© 2022 MathsMemory

Question 2

Iqbul wants to buy a tomato ketchup bottle. He needs 3Kg of sauce for his party.

Sauce Savers	Sauces for all
£3 for one 500 g bottle Buy 2 bottles , get one free	£5 for one 1 Kg bottle 25% off final price.

Which supermarket offers better value for money? Justify your answer.

Grade 4 (4 Marks)
Calculator

Congratulations. You have completed this topic.

Now go back to your revision planner and rate yourself out of 10.

© 2022 MathsMemory